CSE 518 - Artificial Intelligence
Homework

Instructor: Shashi Prabh

Chapter 13. Probabilistic reasoning, Bayesian Networks

13.1 We have a bag of three biased coins a, b, and c with probabilities of coming up heads of 20%, 60%, and 80%, respectively. One coin is drawn randomly from the bag (with equal likelihood of drawing each of the three coins), and then the coin is flipped three times to generate the outcomes X_1, X_2, and X_3.

a. Draw the Bayesian network corresponding to this setup and define the necessary CPTs.

b. Calculate which coin was most likely to have been drawn from the bag if the observed flips come out heads twice and tails once.

13.2 Equation 13.1 defines the joint distribution represented by a Bayesian network in terms of the parameters $\theta(X_i \mid Parents(X_i))$. This exercise asks you to derive the equivalence between the parameters and the conditional probabilities $\mathbf{P}(X_i \mid Parents(X_i))$ from this definition.

a. Consider a simple network $X \rightarrow Y \rightarrow Z$ with three Boolean variables. Use 12.3 and 12.8 [$\mathbf{P}(Y) = \sum_z \mathbf{P}(Y|z)P(z)$] to express the conditional probability $P(z \mid y)$ as the ratio of two sums, each over entries in the joint distribution $\mathbf{P}(X, Y, Z)$.

b. Now use Equation 13.1 to write this expression in terms of the network parameters $\theta(X)$, $\theta(Y \mid X)$, and $\theta(Z \mid Y)$.

13.3

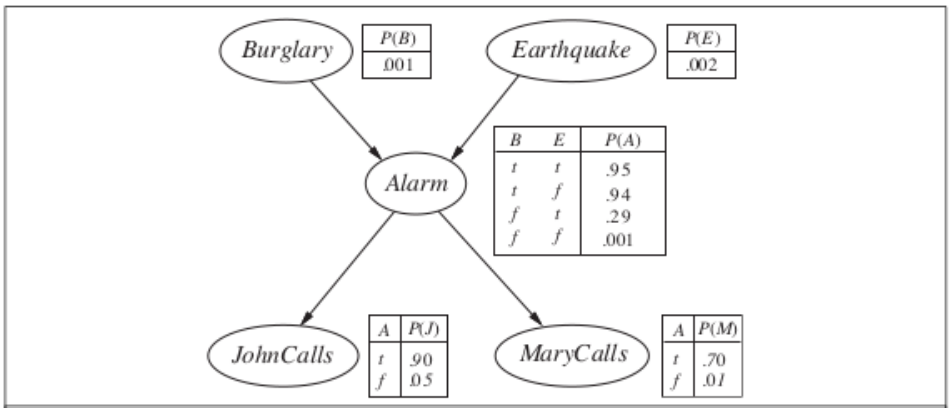

Consider the Bayesian network in Figure 1.

a. If no evidence is observed, are $Burglary$ and $Earthquake$ independent? Prove this from the numerical semantics and from the topological semantics.

b. If we observe $Alarm = true$, are $Burglary$ and $Earthquake$ independent? Justify your answer by calculating whether the probabilities involved satisfy the definition of conditional independence.

Figure 14.2 A typical Bayesian network, showing both the topology and the conditional probability tables (CPTs). In the CPTs, the letters B, E, A, J, and M stand for *Burglary*, *Earthquake*, *Alarm*, *JohnCalls*, and *MaryCalls*, respectively.

Figure 1: Exercise 13.3

13.4 Suppose that in a Bayesian network containing an unobserved variable Y, all the variables in the Markov blanket $MB(Y)$ have been observed.

a. Prove that removing the node Y from the network will not affect the posterior distribution for any other unobserved variable in the network.

b. Discuss whether we can remove Y if we are planning to use (i) rejection sampling and (ii) likelihood weighting.

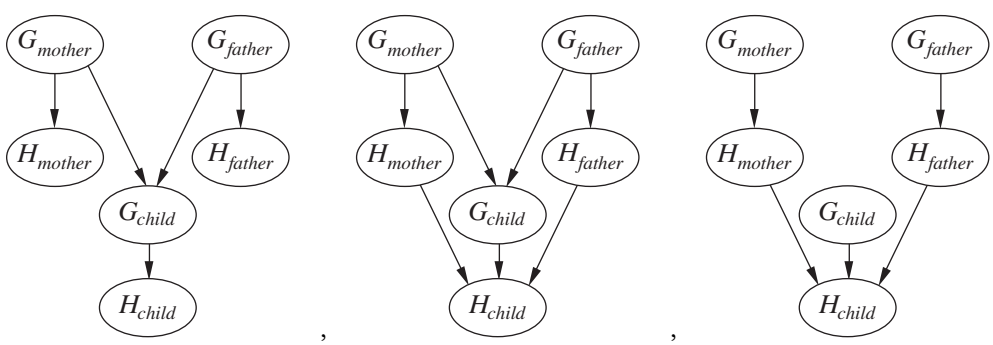

Figure 2: Three possible structures for a Bayesian network describing genetic inheritance of handedness.

13.5 Let H_x be a random variable denoting the handedness of an individual x, with possible values l or r. A common hypothesis is that left- or right-handedness is inherited by a simple mechanism; that is, perhaps there is a gene G_x, also with values l or r, and perhaps actual handedness turns out mostly the same (with some probability s) as the gene an individual possesses. Furthermore, perhaps the gene itself is equally likely to be inherited from either of an individual's parents, with a small nonzero probability m of a random mutation flipping the handedness.

a. Which of the three networks in Figure 2 claim that $\mathbf{P}(G_{father}, G_{mother}, G_{child}) = \mathbf{P}(G_{father})\mathbf{P}(G_{mother})\mathbf{P}(G_{child})$?

b. Which of the three networks make independence claims that are consistent with the hypothesis about the inheritance of handedness?

c. Which of the three networks is the best description of the hypothesis?

d. Write down the CPT for the G_{child} node in network (a), in terms of s and m.

e. Suppose that $P(G_{father} = l) = P(G_{mother} = l) = q$. In network (a), derive an expression for $P(G_{child} = l)$ in terms of m and q only, by conditioning on its parent nodes.

f. Under conditions of genetic equilibrium, we expect the distribution of genes to be the same across generations. Use this to calculate the value of q, and, given what you know about handedness in humans, explain why the hypothesis described at the beginning of this question must be wrong.

13.6

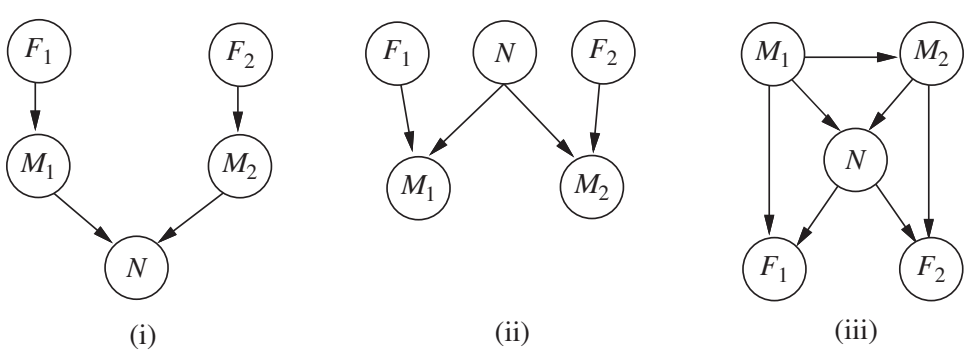

Figure 3: Exercise 13.6

Two astronomers in different parts of the world make measurements M_1 and M_2 of the number of stars N in some small region of the sky, using their telescopes. Normally, there is a small possibility e of error by up to one star in each direction. Each telescope can also (with a much smaller probability f) be badly out of focus (events F_1 and F_2), in

which case the scientist will undercount by three or more stars (or if N is less than 3, fail to detect any stars at all). Consider the three networks shown in Figure 3.

a. Which of these Bayesian networks are correct (but not necessarily efficient) representations of the preceding information?

b. Which is the best network? Explain.

c. Write out a conditional distribution for $\mathbf{P}(M_1 \mid N)$, for the case where $N \in \{1, 2, 3\}$ and $M_1 \in \{0, 1, 2, 3, 4\}$. Each entry in the conditional distribution should be expressed as a function of the parameters e and/or f.

d. Suppose $M_1 = 1$ and $M_2 = 3$. What are the *possible* numbers of stars if you assume no prior constraint on the values of N?

e. What is the *most likely* number of stars, given these observations? Explain how to compute this, or if it is not possible to compute, explain what additional information is needed and how it would affect the result.

13.7 Consider the variable elimination algorithm in Figure 4.

a. Section 13.3 applies variable elimination to the query

$$\mathbf{P}(Burglary \mid JohnCalls = true, MaryCalls = true) \ .$$

Perform the calculations indicated and check that the answer is correct.

b. Count the number of arithmetic operations performed, and compare it with the number performed by the enumeration algorithm.

c. Suppose a network has the form of a *chain*: a sequence of Boolean variables $X_1, \ldots, X_n$ where $Parents(X_i) = \{X_{i-1}\}$ for $i = 2, \ldots, n$. What is the complexity of computing $\mathbf{P}(X_1 \mid X_n = true)$ using enumeration? Using variable elimination?

d. Prove that the complexity of running variable elimination on a polytree network is linear in the size of the tree for any variable ordering consistent with the network structure.

```
function ELIMINATION-ASK(X, e, bn) returns a distribution over X
   inputs: X, the query variable
           e, observed values for variables E
           bn, a Bayesian network specifying joint distribution P(X_1, ..., X_n)

   factors ← [ ]
   for each var in ORDER(bn.VARS) do
       factors ← [MAKE-FACTOR(var, e)|factors]
       if var is a hidden variable then factors ← SUM-OUT(var, factors)
   return NORMALIZE(POINTWISE-PRODUCT(factors))
```

Figure 14.11 The variable elimination algorithm for inference in Bayesian networks.

Figure 4: Exercise 13.7